Year 1 Maths Activity Mat: Autumn 1

Section 1

Double these numbers.

2 → ☐ 3 → ☐

Section 2

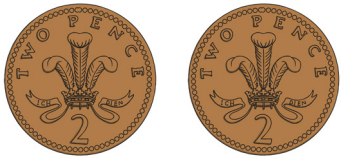

Add the coins.

☐

Section 3

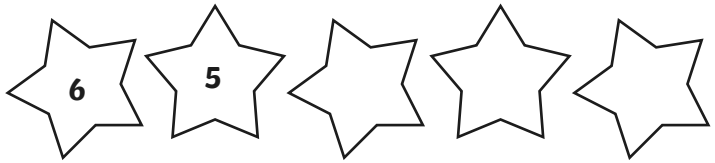

Count back. Fill in the missing numbers.

Section 4

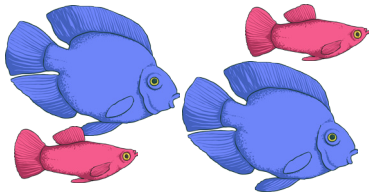

There are 2 pink fish and 2 blue fish.
How many fish are there altogether?

☐

Section 5

Put a circle around the odd numbers.

1 3

4 2 5

Section 6

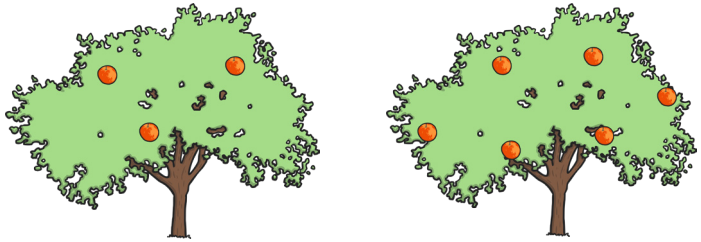

Tick the tree with the fewest apples.

Section 7

1 less than 7 is → ☐

1 less than 5 is → ☐

1 less than 9 is → ☐

Section 8

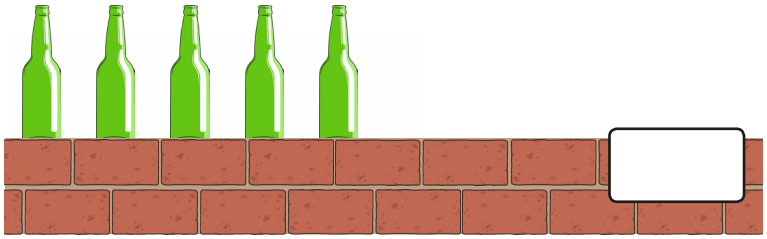

Add 1 more bottle.
How many bottles are there now?

Three Little Pigs

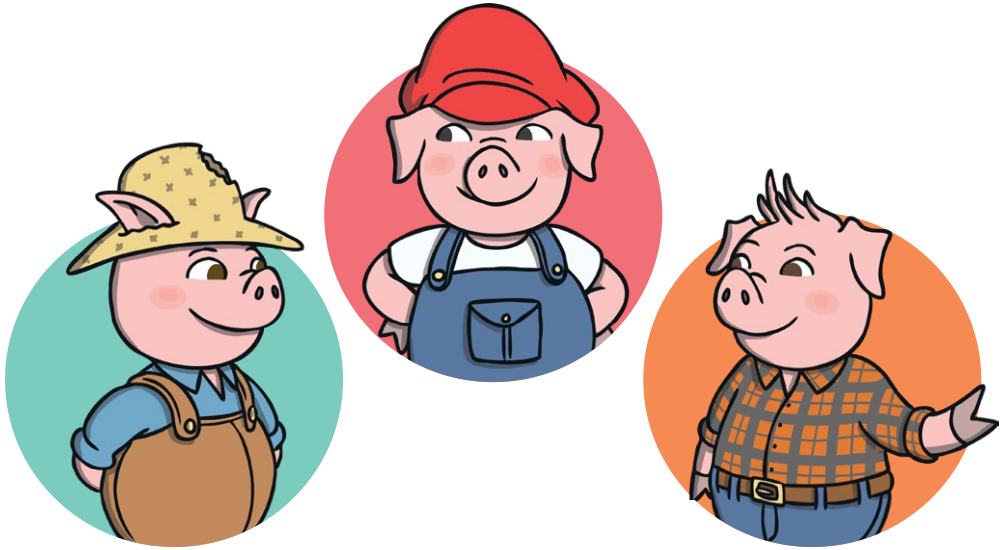

9 One little pig had to camp in a tent
12 after the mishap.

21 There were no sticks left to fix his cabin.

32 One little pig had to sleep in a steel shed at
37 the end of a farmyard.

42 His hut was in tatters!

51 One little pig still had a strong, brick shelter
58 with three rooms. That pig was smug.

Quick Questions

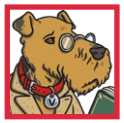

1. Find and copy one phrase that means the same as 'ruined'.

_____

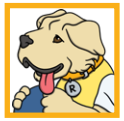

2. How many rooms did the brick shelter have? Tick one.

- ◯ three
- ◯ six
- ◯ thirteen

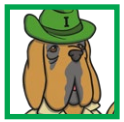

3. How do you think the first two pigs are feeling? Why?

_____

_____

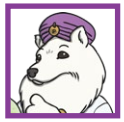

4. What might the pig with the brick shelter do next?

_____

_____

Friday 1st March - Emergency School Closure

In school this half-term, each class is learning about a different inventor. During today's school closure, children might research their class inventor and present their learning in their own way. This could be a poster, a mini-book, a leaflet or any other presentation method that they choose.

Families are very welcome to complete family projects if time and resources allow.

Many thanks for your understanding today.

Inventors

Year 1- Antoni Gaudi and his incredible structures.

Year 2 - Richard Arkwright and the Industrial Revolution.

Year 3- Lucienne Day and her influence on textile patterns.

Year 4- Thomas Edison and the incandescent light bulb.

Year 5- Garrett Morgan and the blue print for WWI gas masks.

Year 6- Bradford Parkinson and the invention of GPS